All About Numbers 11 to 20

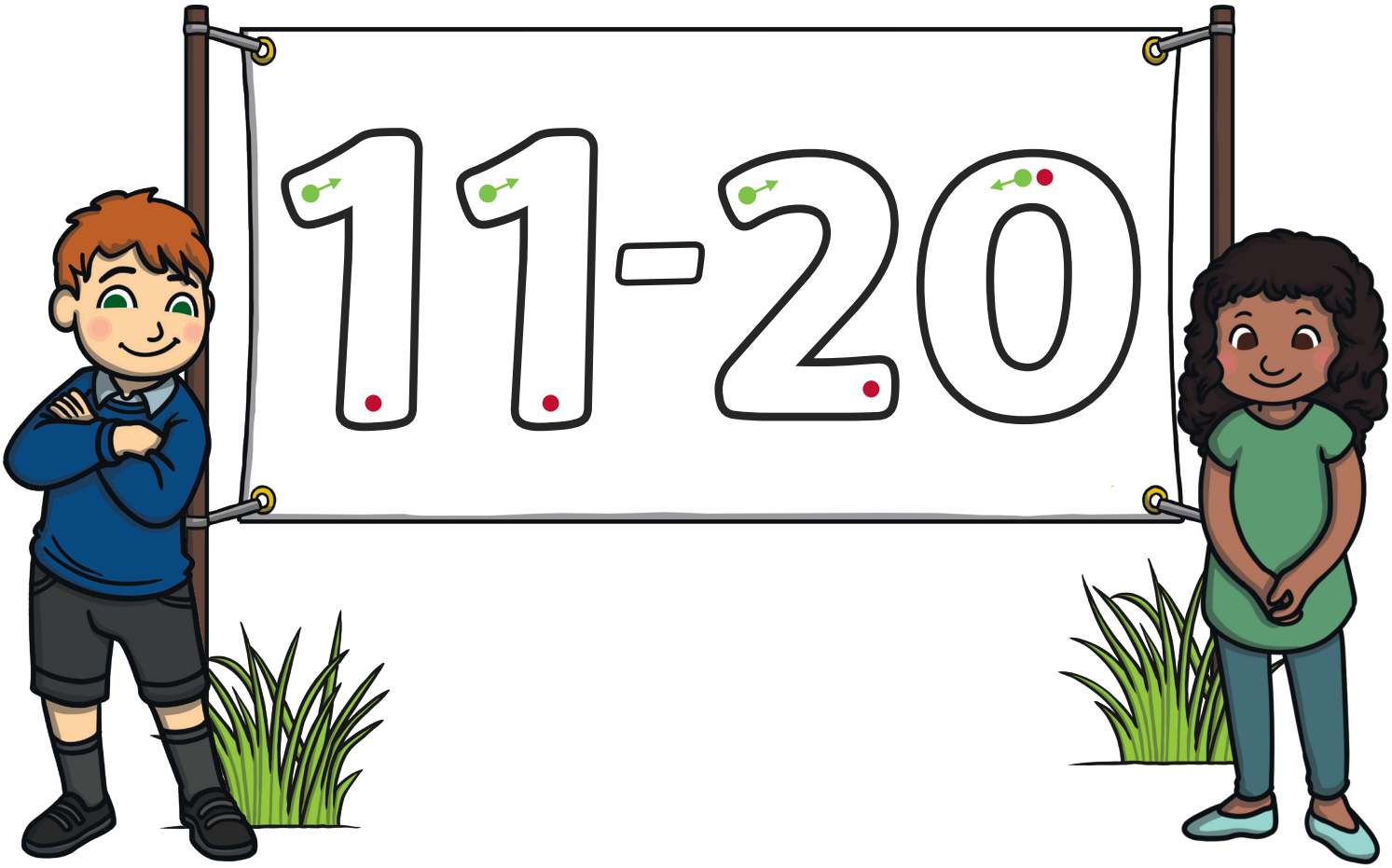

Number Formation Activity Booklet

REGENT STUDIES
Focused education on life's walk!
www.regentstudies.com

All about the Number...

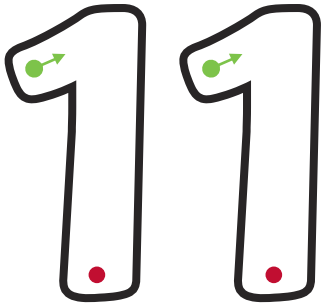

Draw 11 dots on the ten-frames.

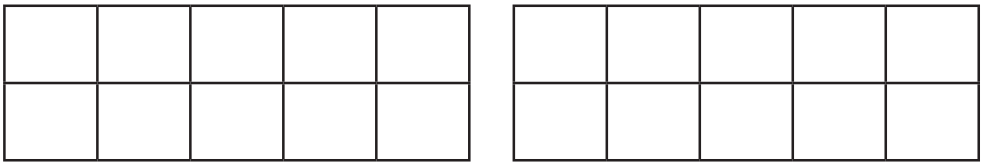

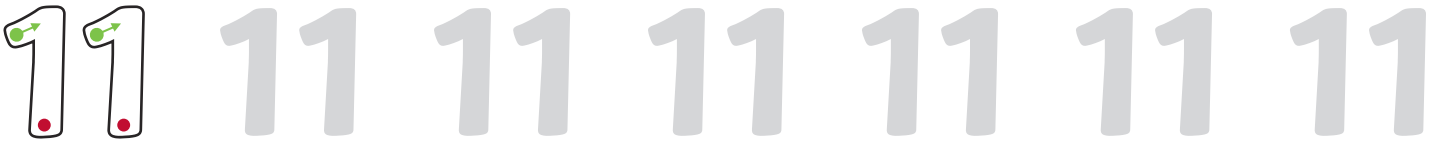

Nancy has 11 coins. Can you draw them?

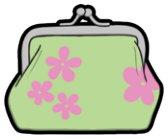

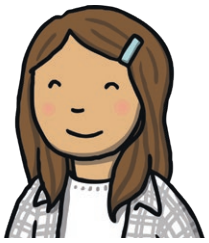

Which sweet jar has 11 sweets? Circle the jar.

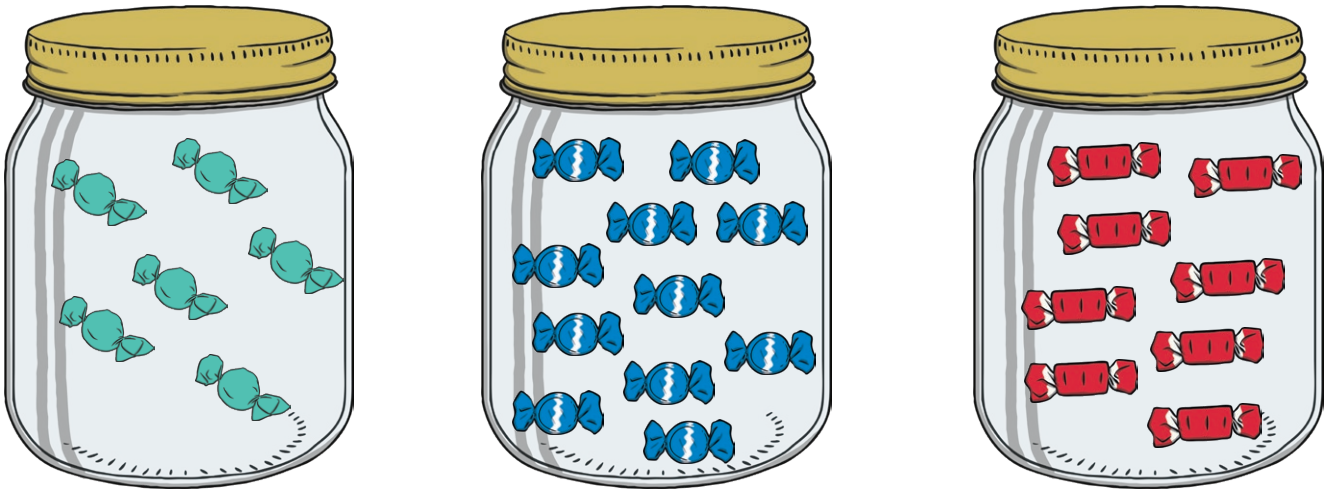

REGENT STUDIES
Focused education on life's walk!
www.regentstudies.com

All about the Number...

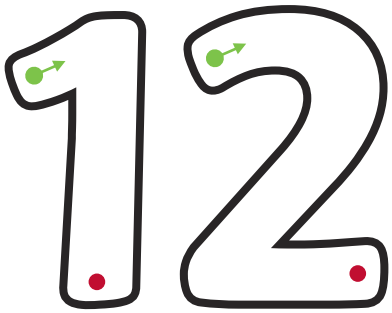

Draw 12 dots on the ten-frames.

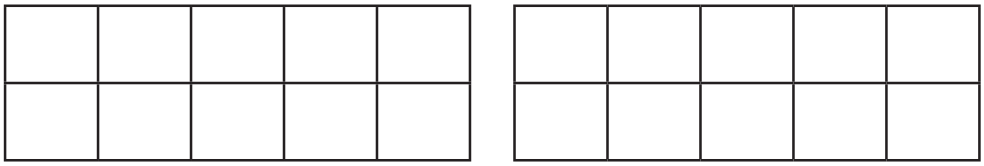

12 12 12 12 12 12

Draw 12 bees buzzing around the hive.

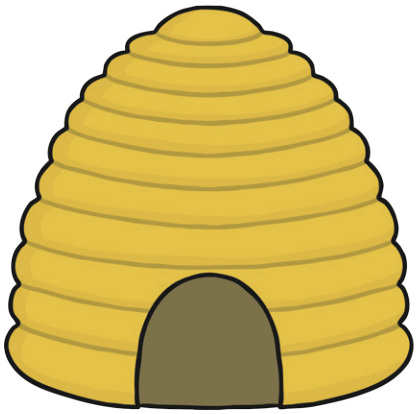

Which sweet jar has 12 sweets? Circle the jar.

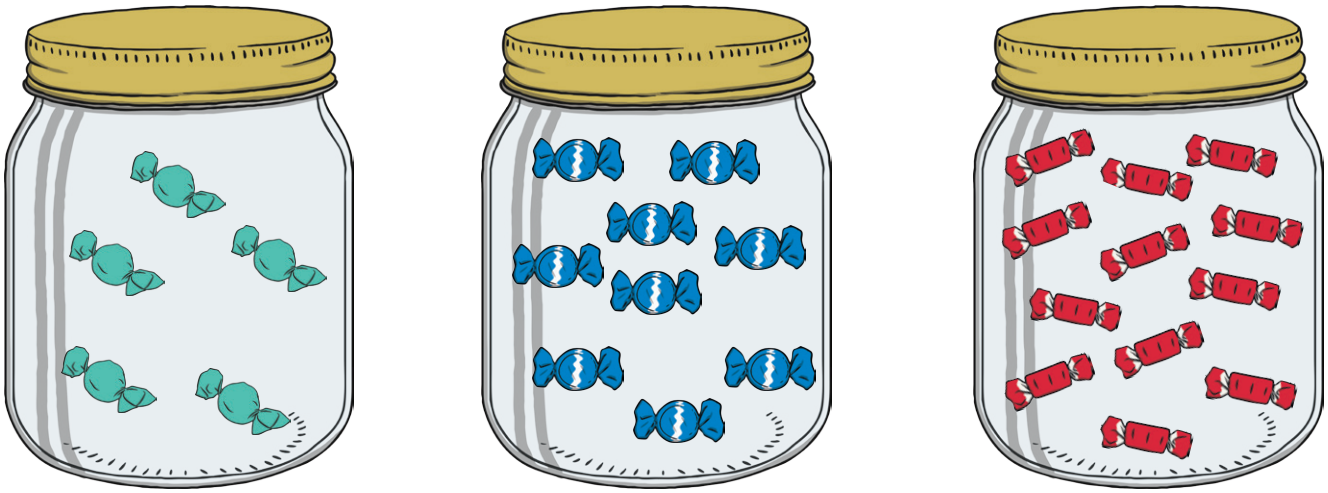

REGENT STUDIES
Focused education on life's walk!
www.regentstudies.com

All about the Number...

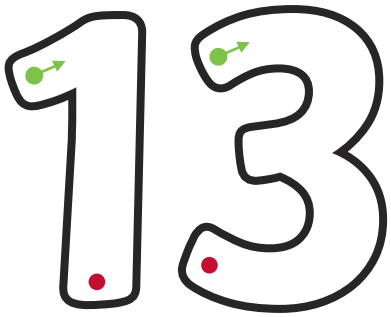

Draw 13 dots on the ten-frames.

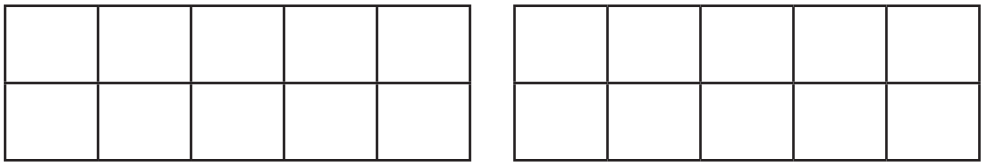

13 13 13 13 13 13

Draw 13 unicorns.

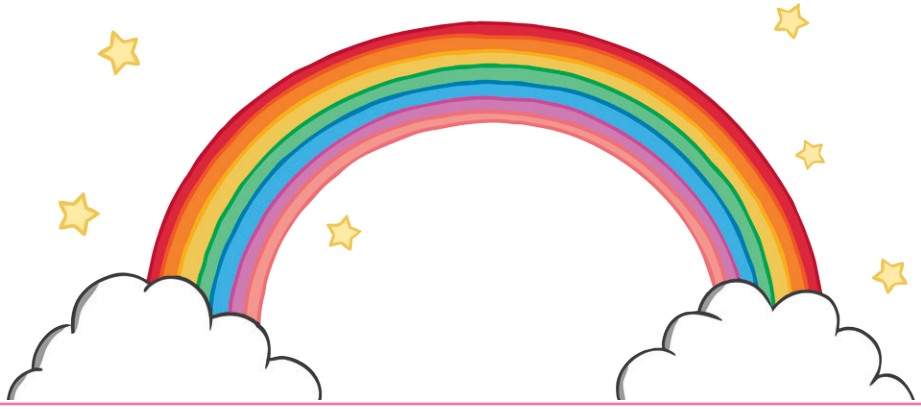

Which sweet jar has 13 sweets? Circle the jar.

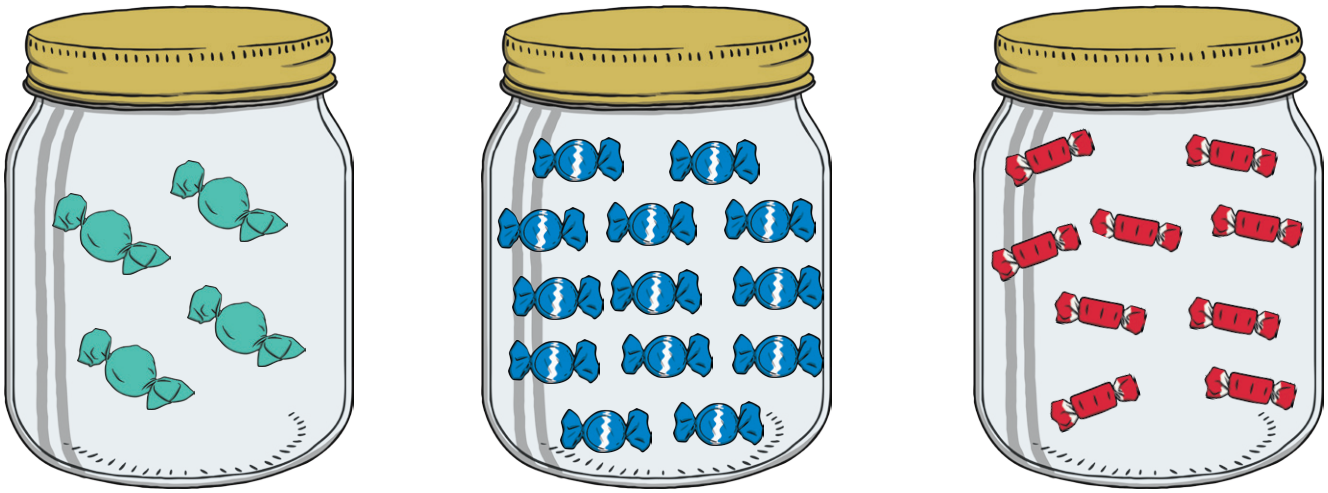

REGENT STUDIES
Focused education on life's walk!
www.regentstudies.com

All about the Number...

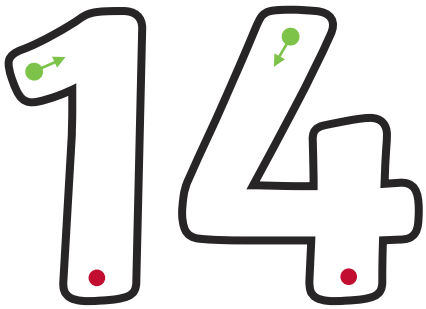

Draw 14 dots on the ten-frames.

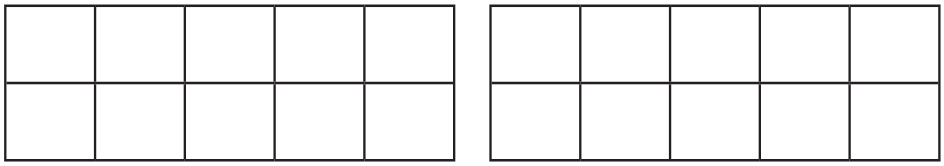

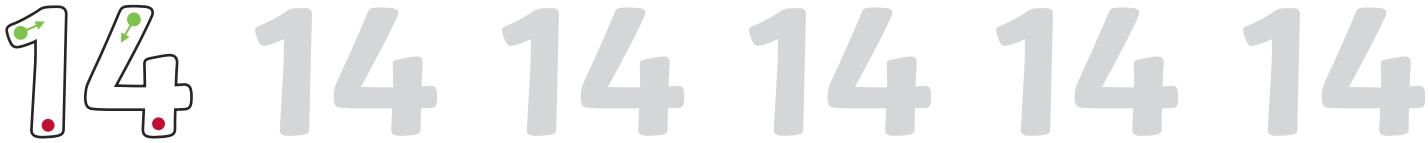

Draw 14 stars in the night sky.

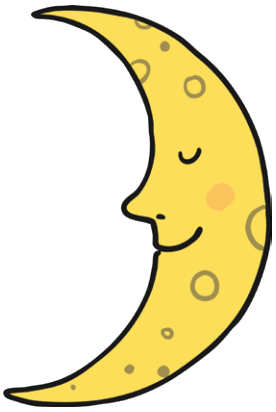

Which sweet jar has 14 sweets? Circle the jar.

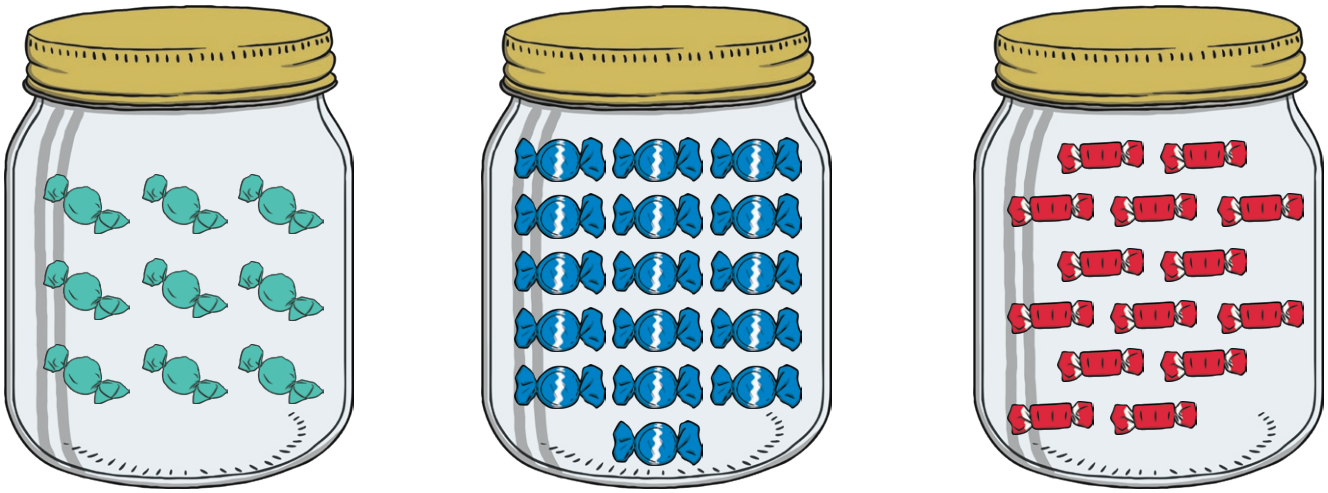

REGENT STUDIES
Focused education on life's walk!
www.regentstudies.com

All about the Number...

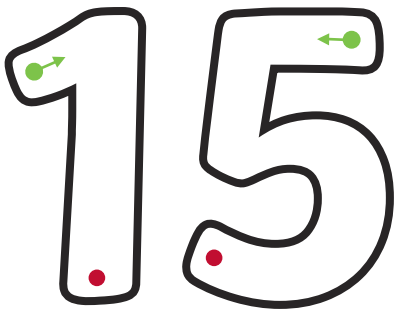

Draw 15 dots on the ten-frames.

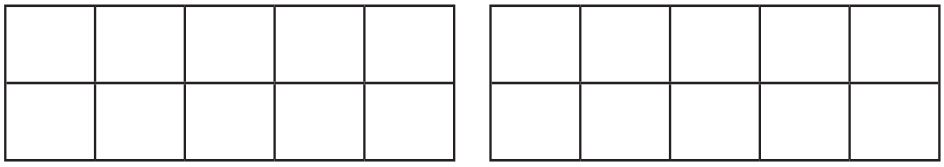

15 15 15 15 15 15

Draw 15 leaves that have fallen from the tree.

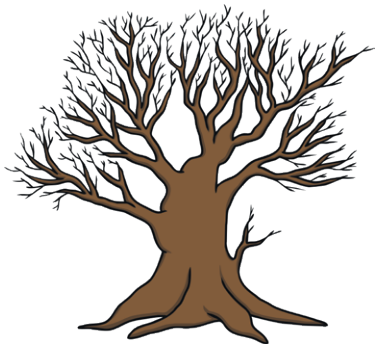

Which sweet jar has 15 sweets? Circle the jar.

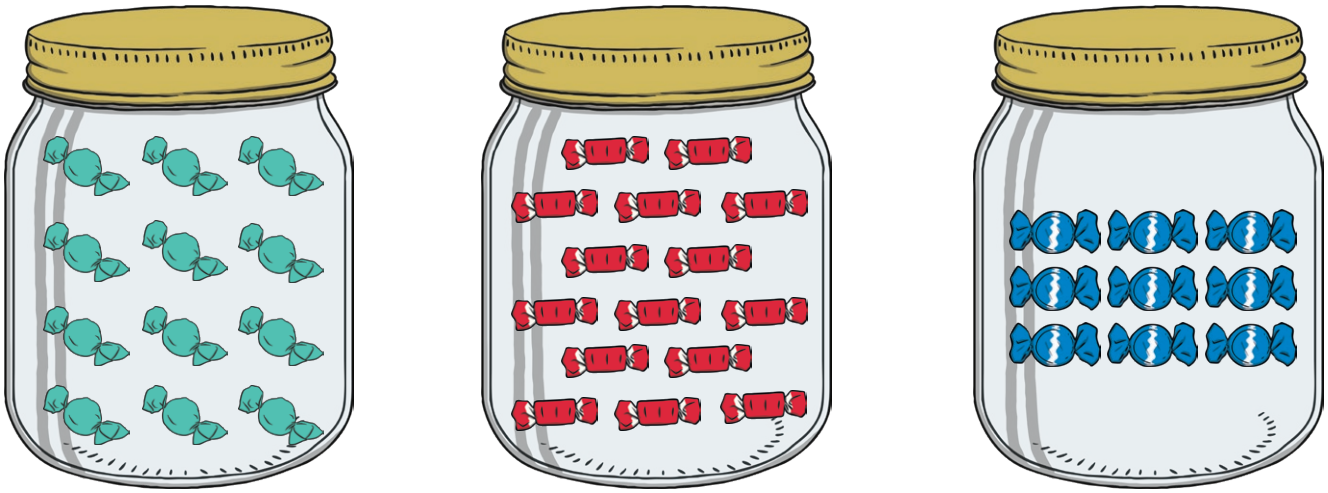

REGENT STUDIES
Focused education on life's walk!
www.regentstudies.com

All about the Number...

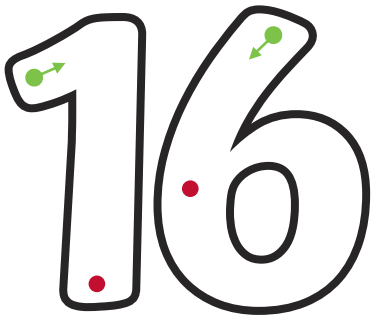

Draw 16 dots on the ten-frames.

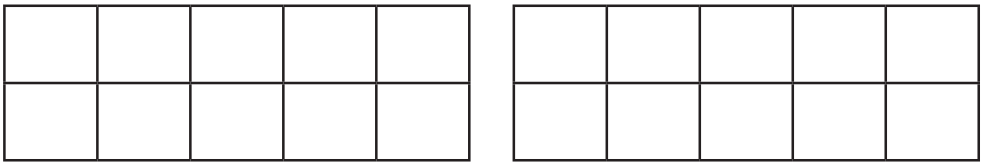

16 16 16 16 16 16

Lucy picked 16 strawberries. Can you draw them?

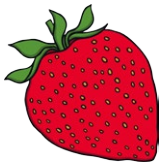

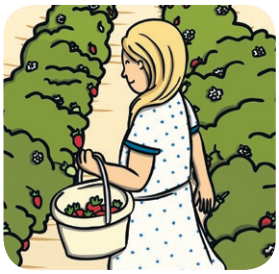

Which sweet jar has 16 sweets? Circle the jar.

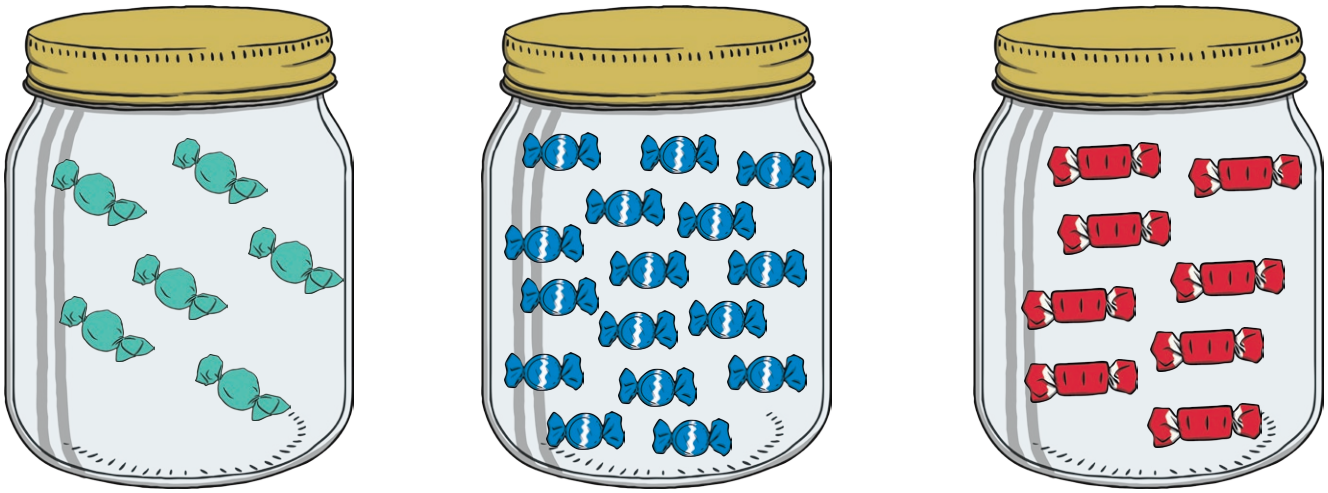

REGENT STUDIES
Focused education on life's walk!
www.regentstudies.com

All about the Number...

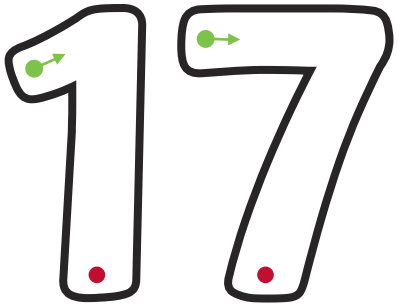

Draw 17 dots on the ten-frames.

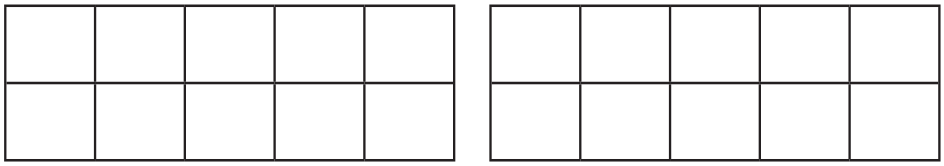

17 17 17 17 17 17

Can you draw 17 candles to go on the birthday cake?

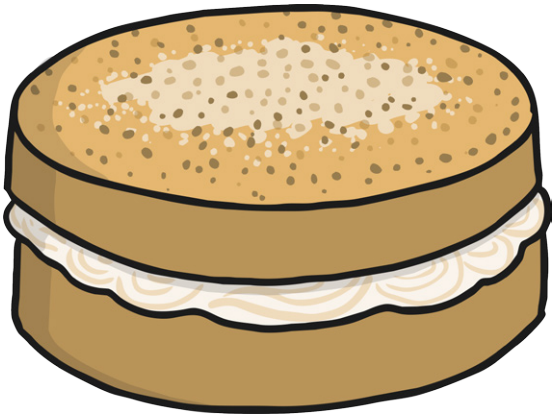

Which sweet jar has 17 sweets? Circle the jar.

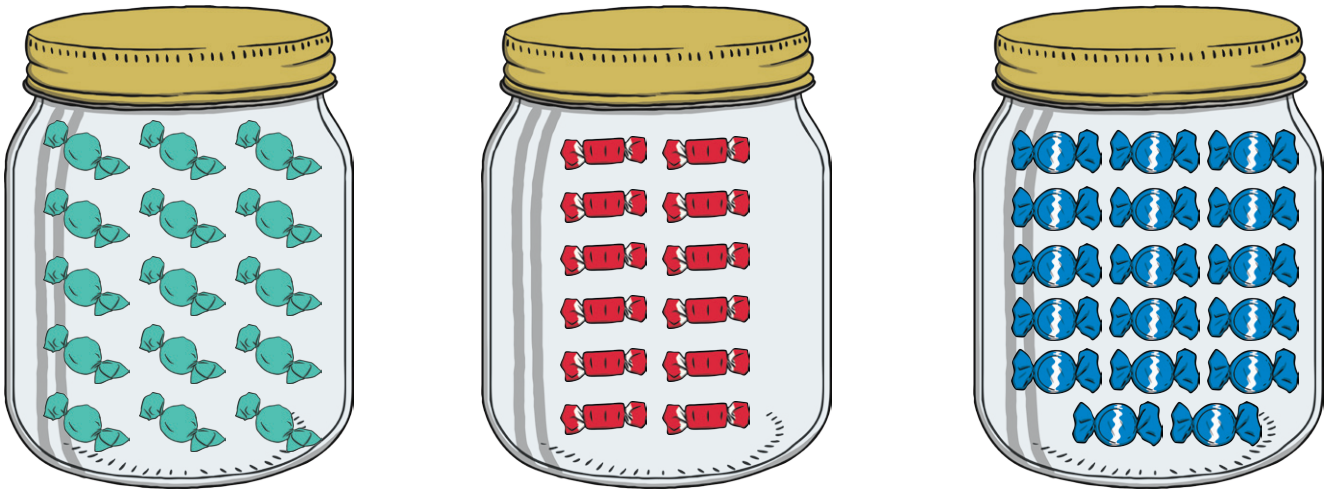

REGENT STUDIES
Focused education on life's walk!
www.regentstudies.com

All about the Number...

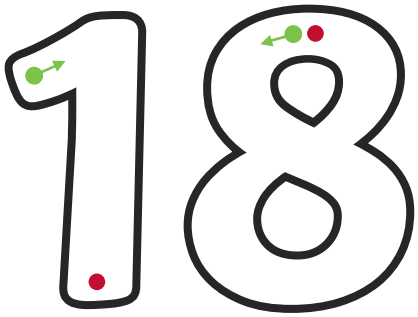

Draw 18 dots on the ten-frames.

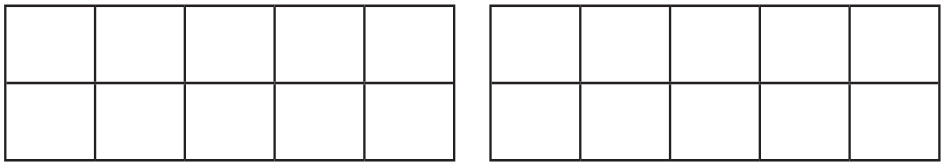

18 18 18 18 18 18

Hattie the hen laid 18 eggs. Can you draw them?

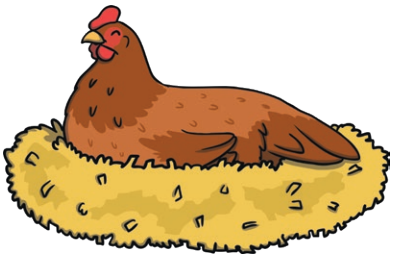

Which sweet jar has 18 sweets? Circle the jar.

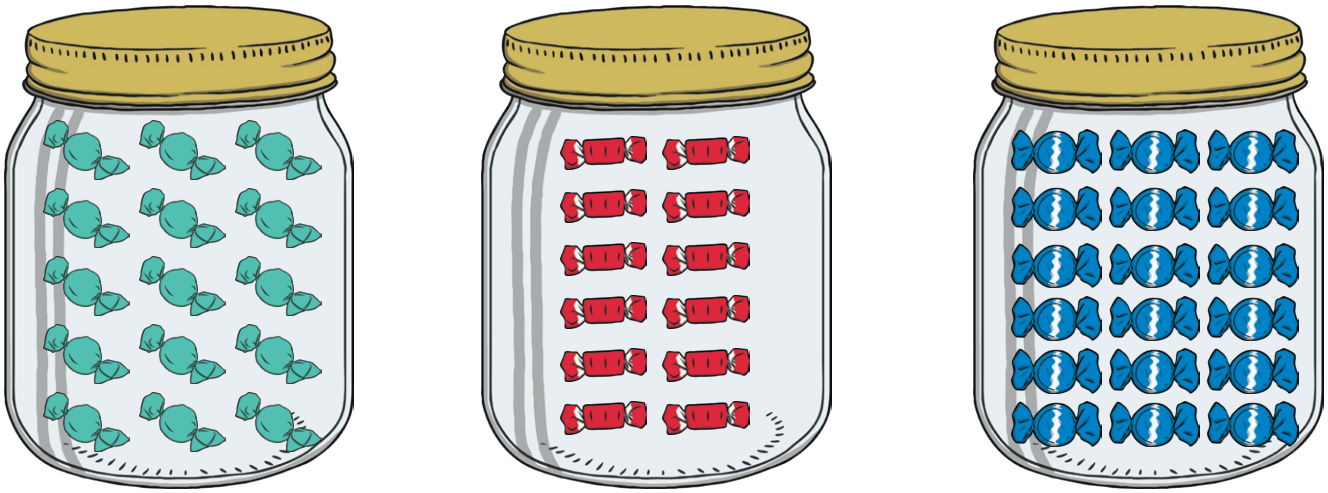

All about the Number...

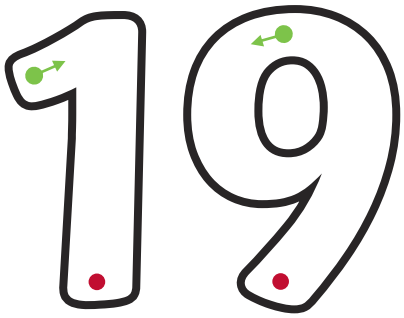

Draw 19 dots on the ten-frames.

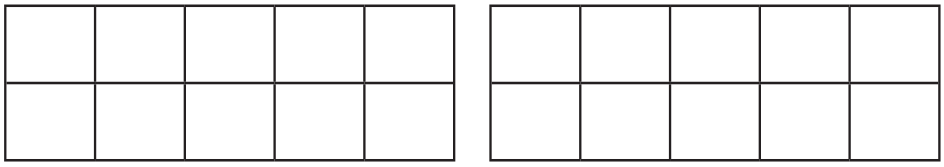

19 19 19 19 19 19

Tom is hammering. He needs 19 nails. Can you draw them?

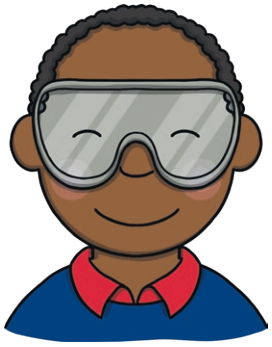

Which sweet jar has 19 sweets? Circle the jar.

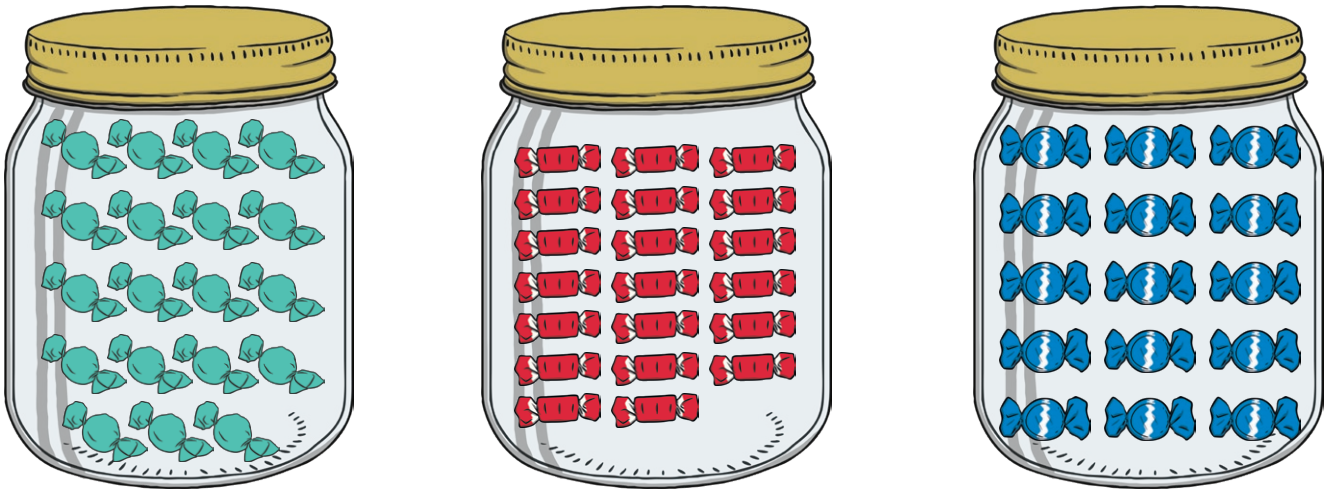

REGENT STUDIES
Focused education on life's walk!
www.regentstudies.com

All about the Number...

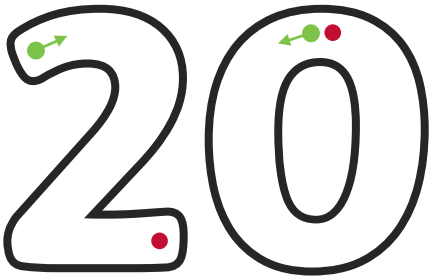

Draw 20 dots on the ten-frames.

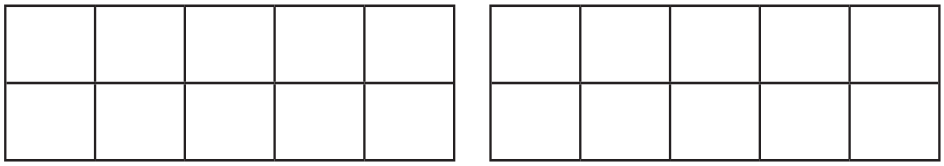

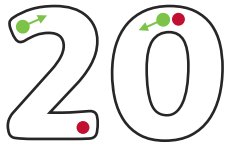

20 20 20 20

Can you draw 20 peas for Jakub to eat?

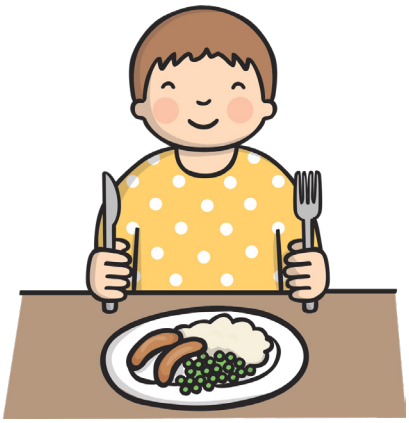

Which sweet jar has 20 sweets? Circle the jar.

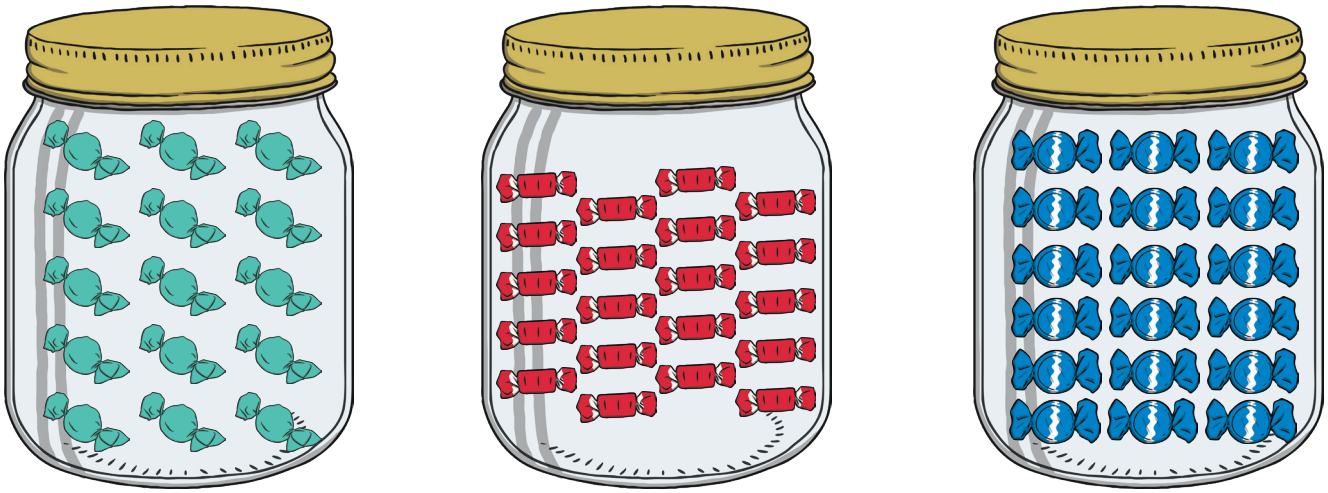

REGENT STUDIES
Focused education on life's walk!
www.regentstudies.com